1ねんせい

さくらんぼけいさん ひきざん ステップ３（1）

ねん　　くみ　なまえ

(1) 12-5=

(2) 16-8=

(3) 13-6=

(4) 12-3=

(5) 11-9=

(6) 15-6=

(7) 14-7=

(8) 11-8=

(9) 16-9=

(10) 12-9=

(11) 14-8=

(12) 16-8=

(13) 13-4=

(14) 11-5=

(15) 17-8=

(16) 12-4=